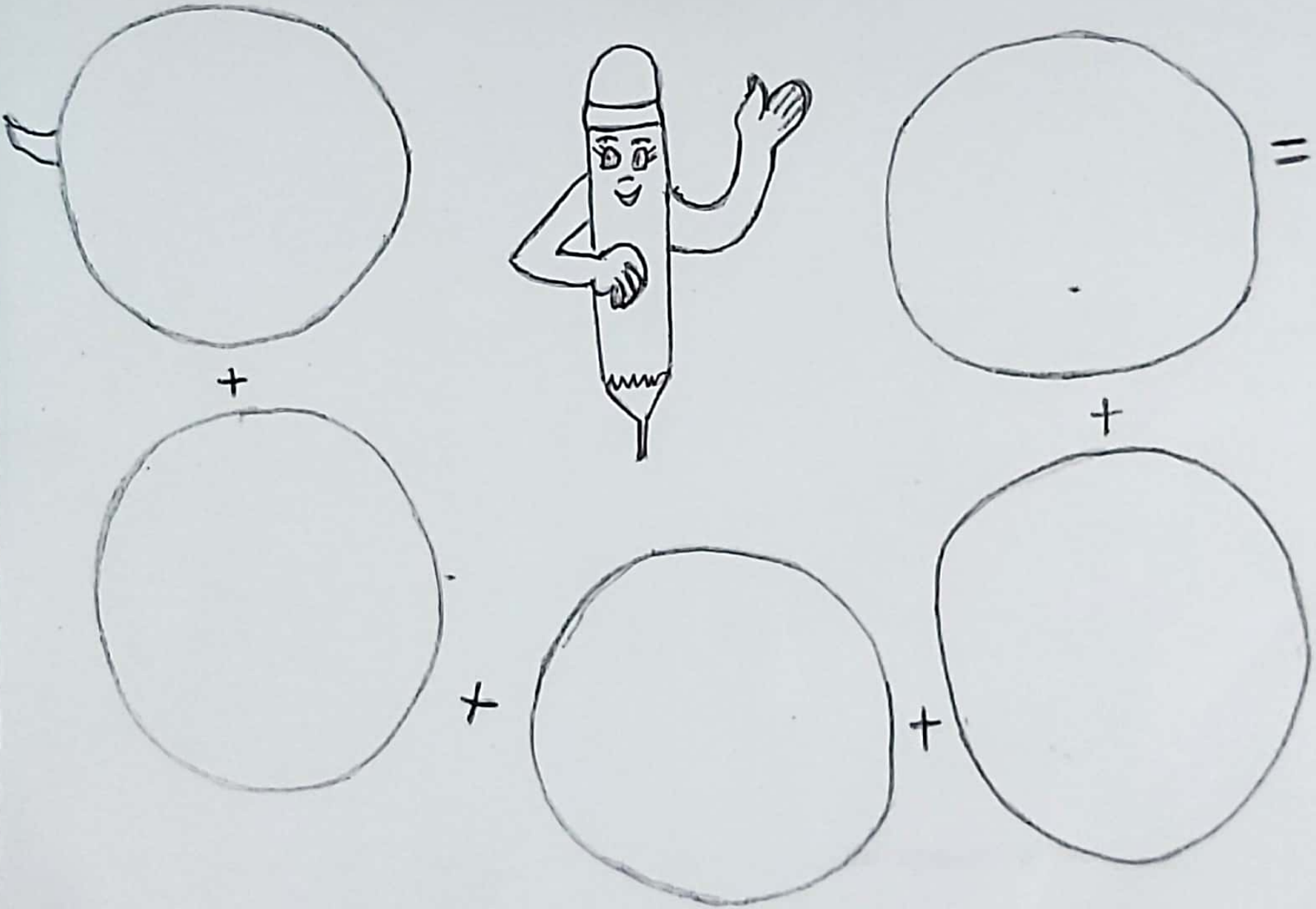

EN CADA CONJUNTO DIBUJA 10 ELEMENTOS, SUMA LO DE CADA UNO Y ESCRIBA EL TOTAL.

Escaneado con CamScanner